Question 2.

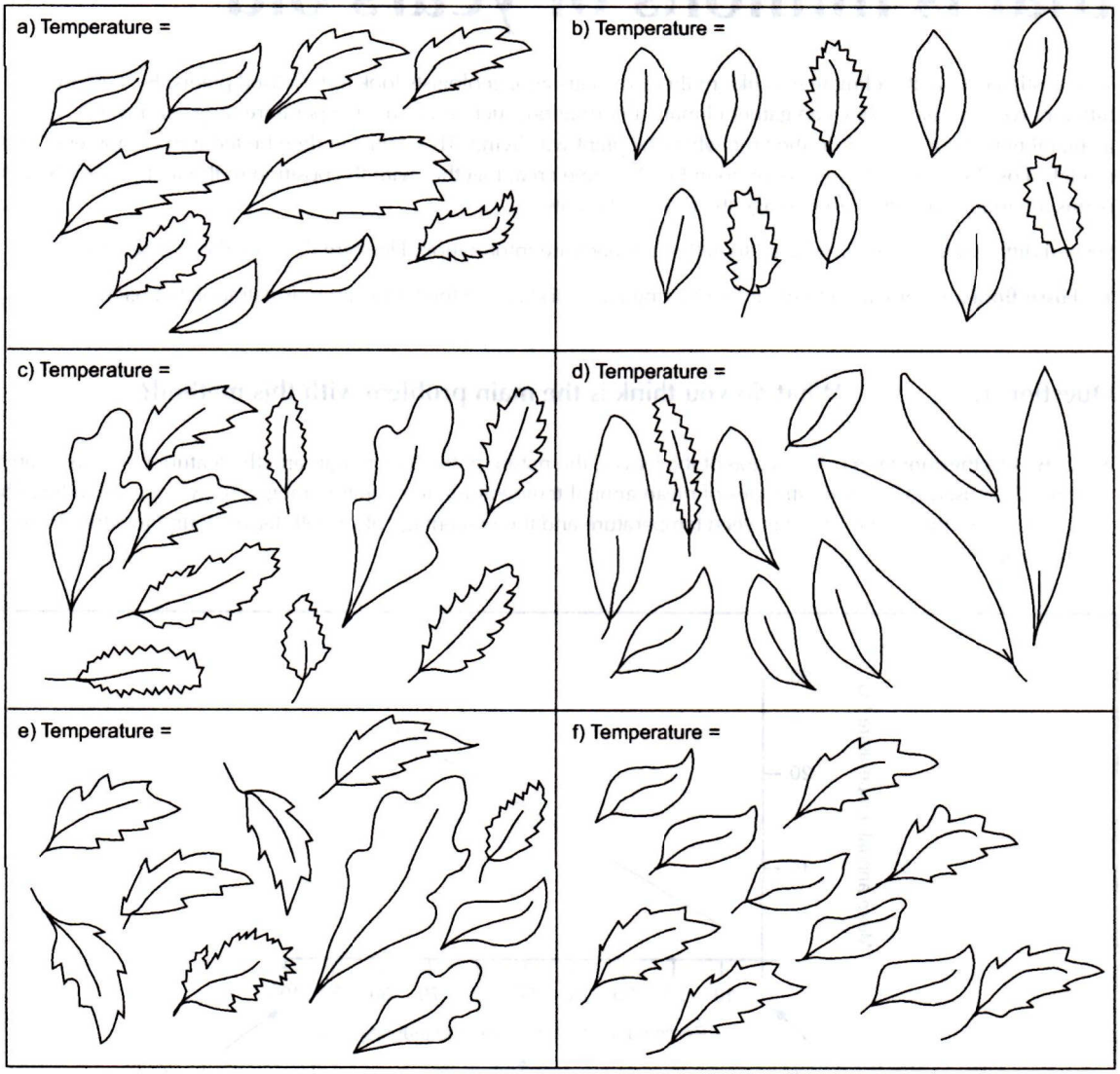

Using the graph, work out the mean annual temperatures if the following leaves were found together in an assemblage.