Name: _____ Form: _____

Recent Changes in Temperature and Carbon Dioxide Levels

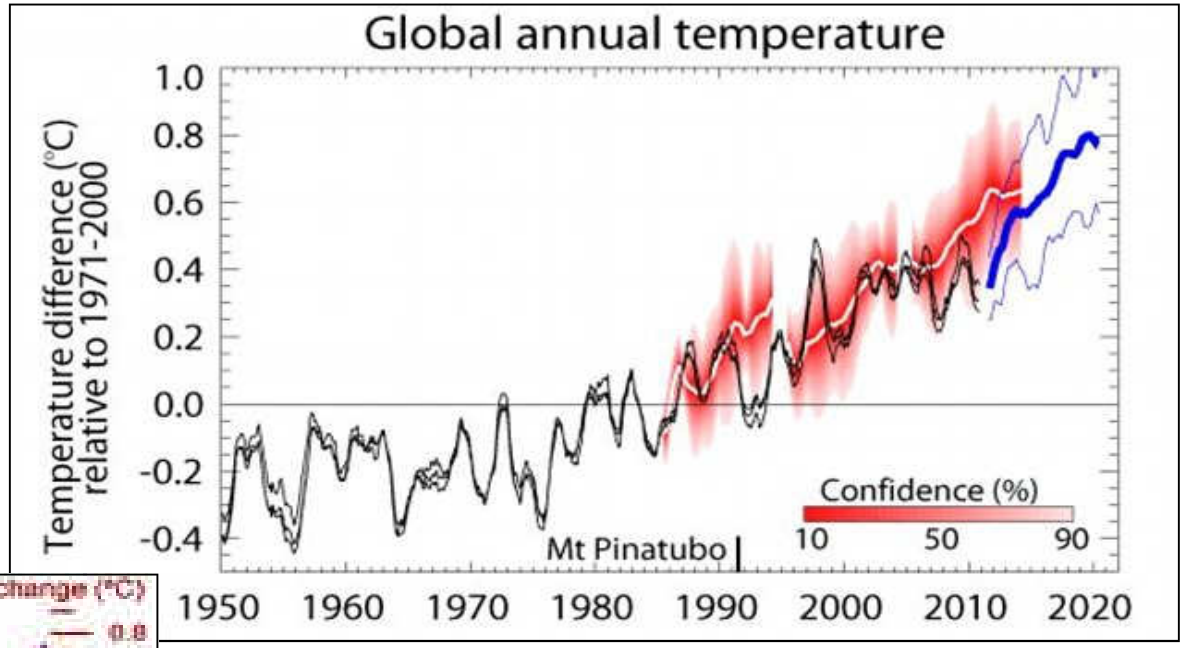

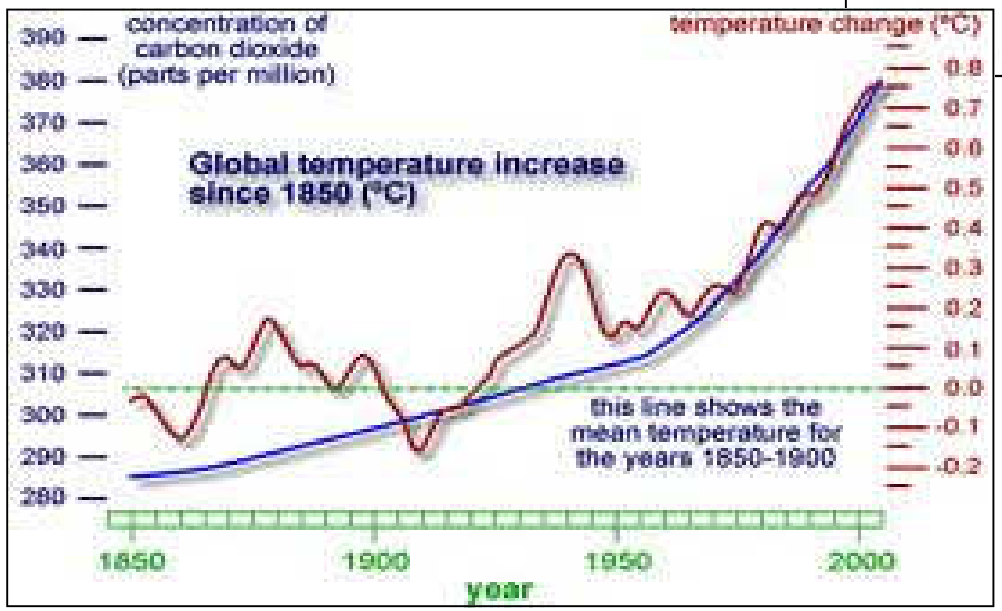

Analysis of Global Annual Temperature

Analysis of the recent Carbon Dioxide increase

What occurred in the late 1800's, early 1900's., and how did it cause a significant increase in CO_2 emissions?

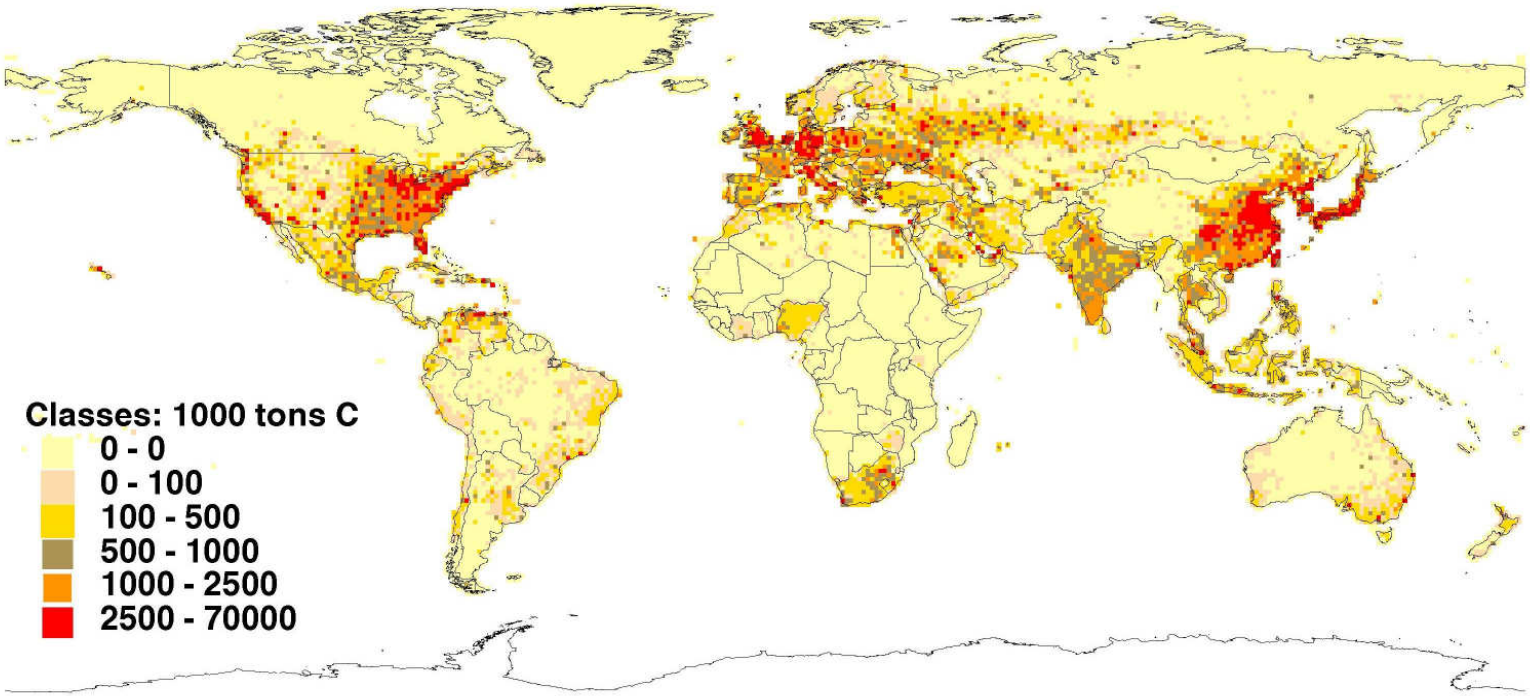

Task

Annotate this map to give reasons for the differences in the emissions of Carbon Dioxide into the atmosphere, between different countries. Think about the countries level of development. Discuss atleast 8 different countries, 4 MEDC and 4 LEDC.