Which satellite image displays which air mass?

A

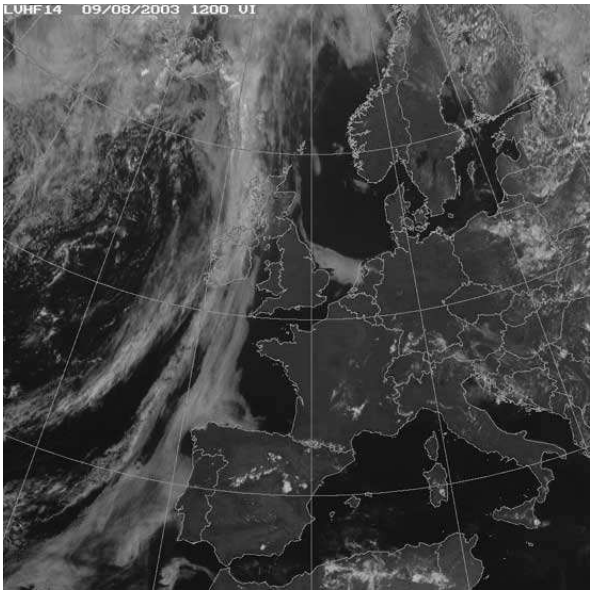

B

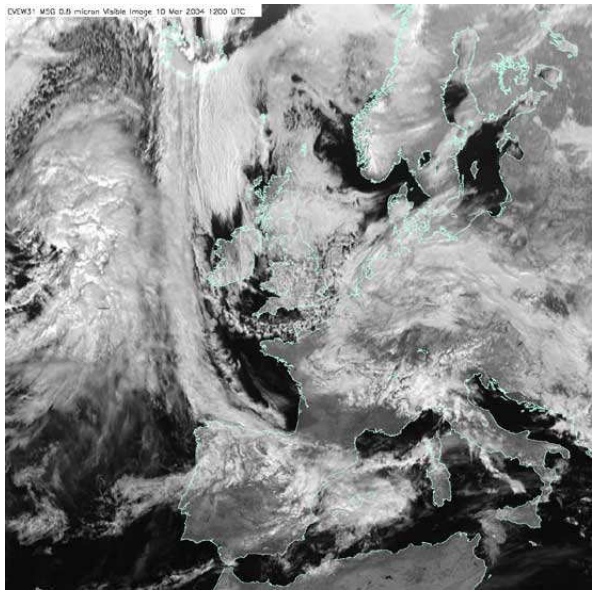

C

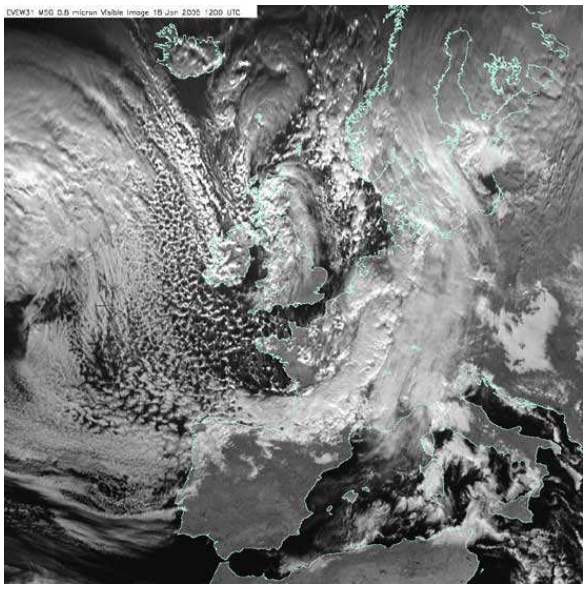

D

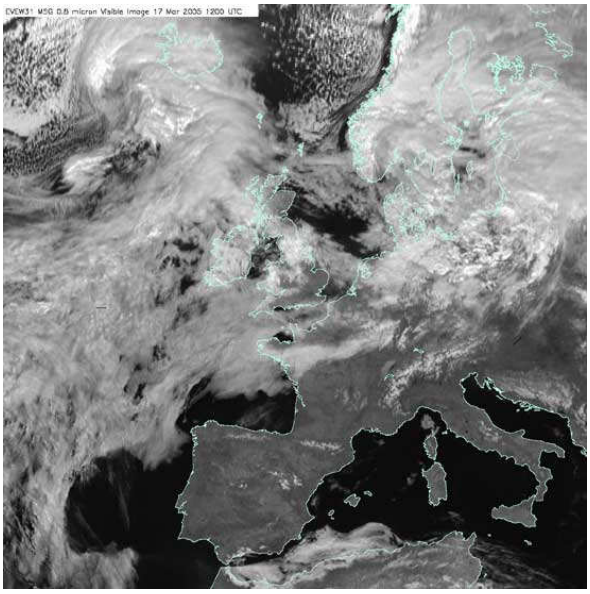

(answers
A = tropical continental, clear skies everywhere in this very dry air, with just isolated thunderstorms
B = polar continental, look for the clear belt of cloud off the west coast of Scandinavia, with cloud increasing as the air crosses the North sea, picking up moisture
C = polar maritime, look for the speckly convective cloud over the ocean and the thick cloud on the west coast of the UK
D – tropical maritime – cloud forms as the air moves north and cools forming flat sheets of cloud. There is no convection as the air is being cooled rather than warmed from below)

RMetS
Royal Meteorological Society